Use it

1.

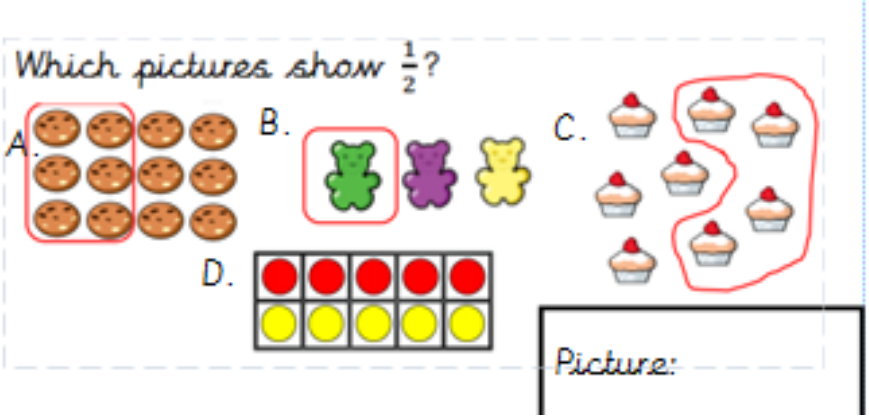

2.

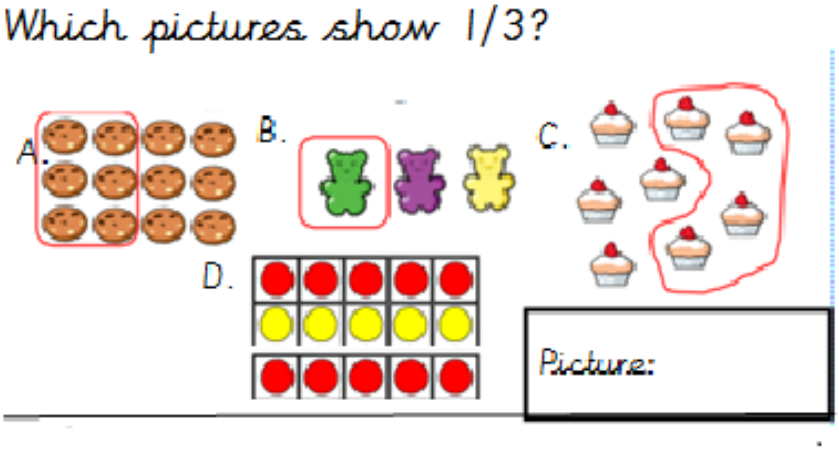

3. Circle the pictures which show a half.

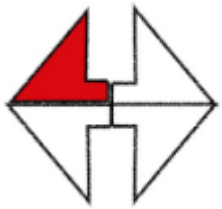

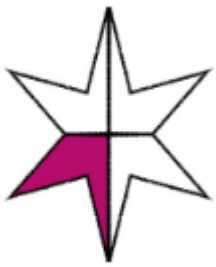

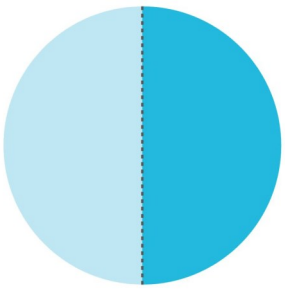

$\frac{1}{2}$

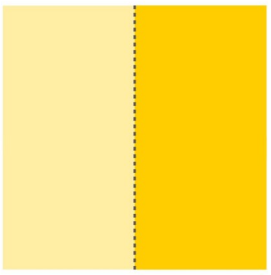

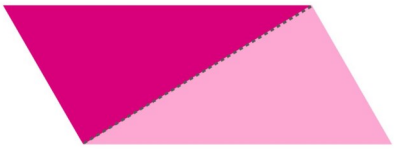

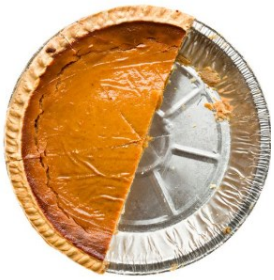

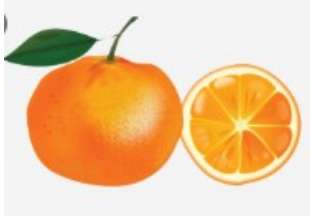

Use it

4. Circle the pictures which show a quarter.

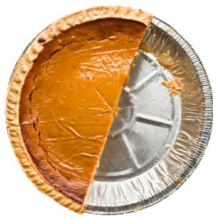

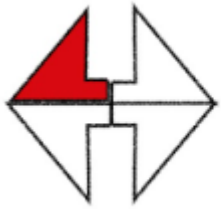

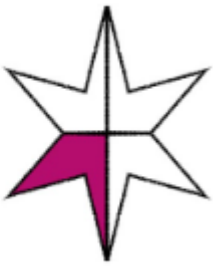

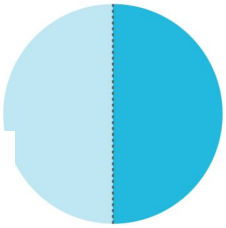

$\frac{1}{2}$

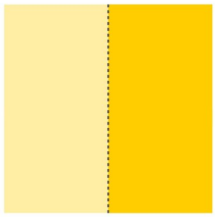

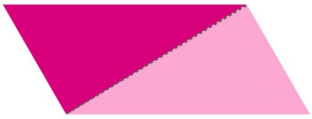

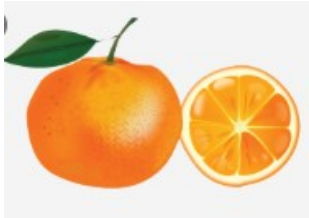

5.

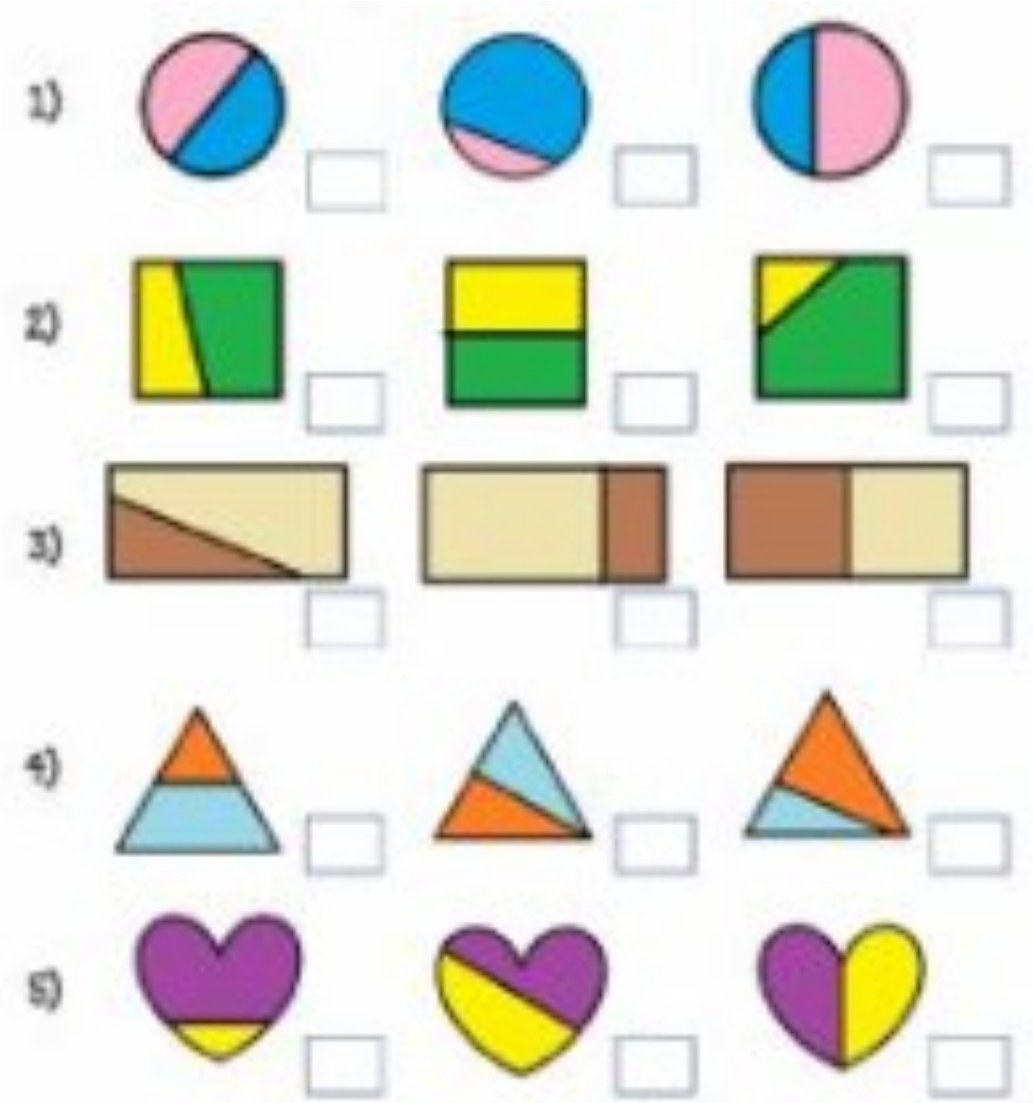

Tick the images which show a half.